Name

Base 10 Blocks - Adding - Picture to Answer, With Carry - Tens and Ones

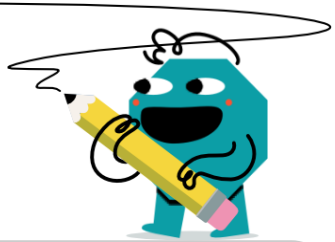

1

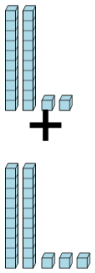

How many blocks are there?

A	B	C
45	3	29
D	**E**	**F**
2080	11	177

2

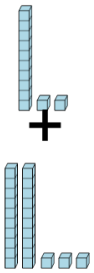

How many blocks are there?

A	B	C
35	25	42
D	**E**	**F**
29	30	1813

3

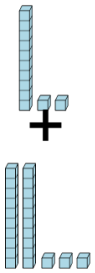

How many blocks are there?

A	B	C
2280	11	20
D	**E**	**F**
35	211	9

4

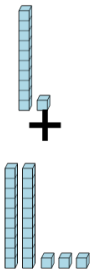

How many blocks are there?

A	B	C
2958	30	302
D	**E**	**F**
34	15	3028

5

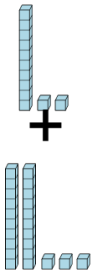

How many blocks are there?

A	B	C
6	35	11
D	**E**	**F**
2447	100	187

6

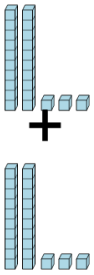

How many blocks are there?

A	B	C
986	2041	3997
D	**E**	**F**
49	31	46

7

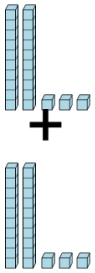

How many blocks are there?

A	B	C
217	999	46
D	**E**	**F**
40	43	3675

8

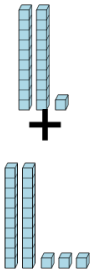

How many blocks are there?

A	B	C
2977	1966	46
D	**E**	**F**
44	9	30

© Mobius Math Academy