Name

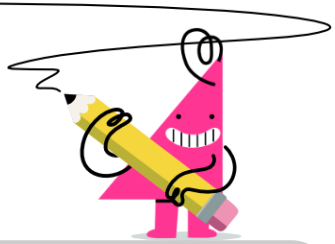

Coin Math - Identify Coins - Name to Picture

1	Select the picture of this coin	A	B	C	**2**	Select the picture of this coin	A	B	C
		10c	1c	5c			5c	10c	25c
	Quarter	D				Dime	D		
		25c					1c		
3	Select the picture of this coin	A	B	C	**4**	Select the picture of this coin	A	B	C
		10c	1c	25c			5c	10c	1c
	Nickel	D				Penny	D		
		5c					25c		