Name

Fraction Dominoes Compare - Same Denominator Above 1

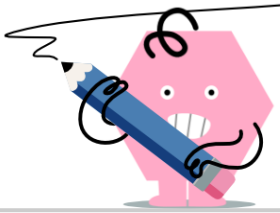

1

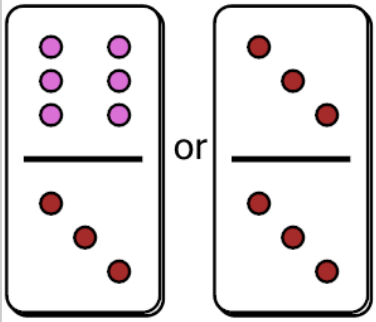

Which domino fraction would be larger?

A 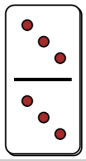

B 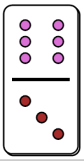

2

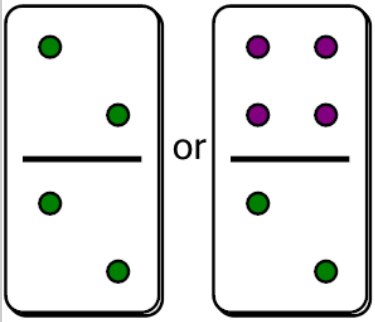

Which domino fraction would be larger?

A 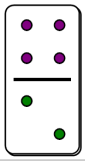

B 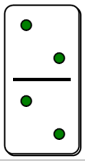

3

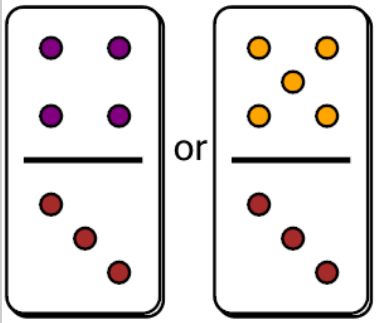

Which domino fraction would be larger?

A 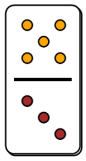

B 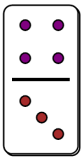

4

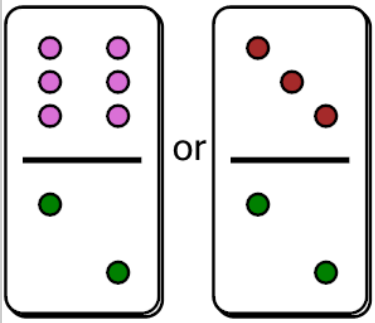

Which domino fraction would be larger?

A 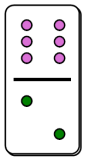

B 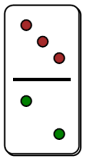

5

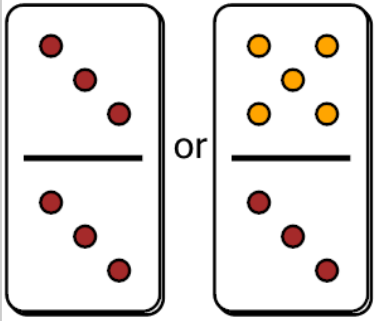

Which domino fraction would be larger?

A 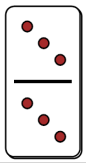

B 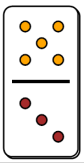

6

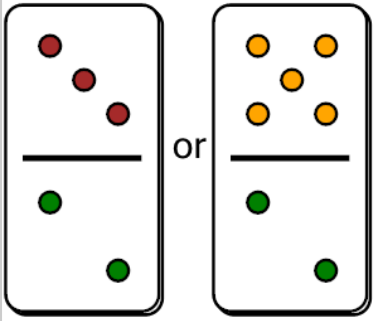

Which domino fraction would be larger?

A 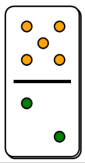

B 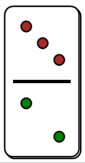

7

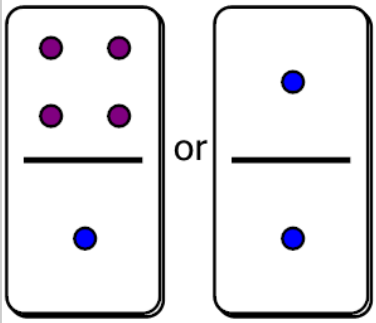

Which domino fraction would be larger?

A 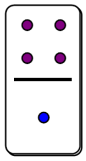

B 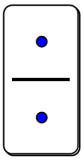

8

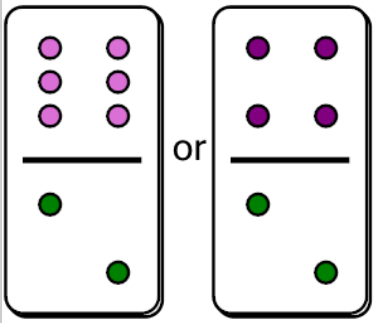

Which domino fraction would be larger?

A 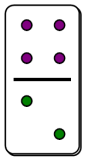

B 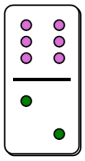