Name

Geometry of Circles - Cyclic Quadrilateral Angles Values

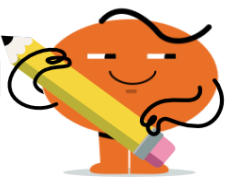

1

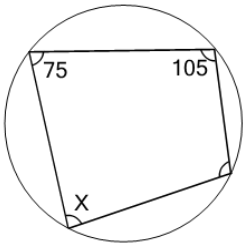

What is angle X?

(not to scale)

A	B	C
95	75	60
D	**E**	**F**
70	80	65

2

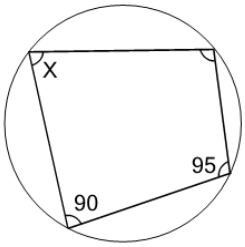

What is angle X?

(not to scale)

A	B	C
110	85	80
D	**E**	
100	75	

3

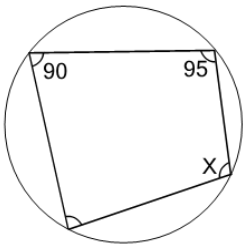

What is angle X?

(not to scale)

A	B	C
90	95	75
D	**E**	**F**
85	110	70

4

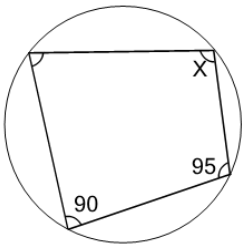

What is angle X?

(not to scale)

A	B	C
100	70	110
D	**E**	**F**
90	105	115

5

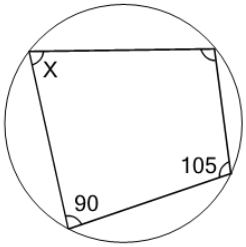

What is angle X?

(not to scale)

A	B	C
50	55	100
D	**E**	
60	75	

6

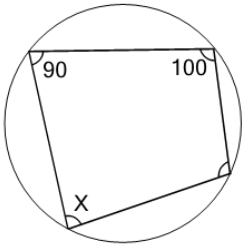

What is angle X?

(not to scale)

A	B	C
75	70	80
D	**E**	
90	105	

7

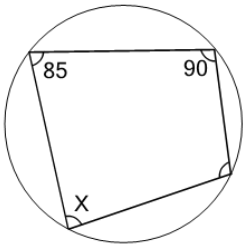

What is angle X?

(not to scale)

A	B	C
80	110	90
D	**E**	
65	75	

8

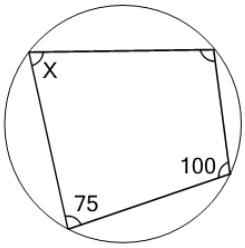

What is angle X?

(not to scale)

A	B	C
95	60	55
D	**E**	
80	85	