Name

Picture Numbers - Counting - Picture to Word

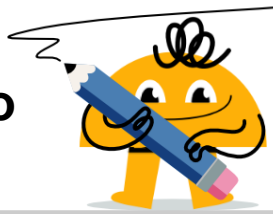

1

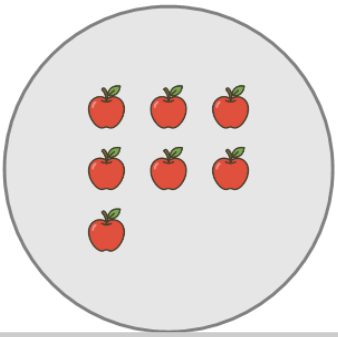

How many apples are shown?

A	B	C
nine	five	seven
D	E	
two	four	

2

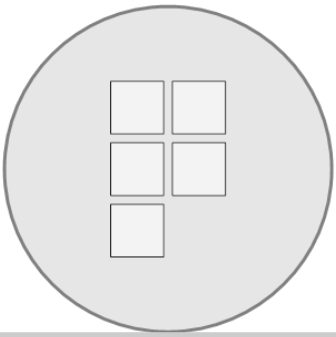

How many squares are shown?

A	B	C
nine	seven	five
D	E	
one	eight	

3

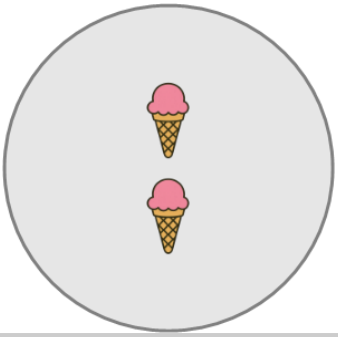

How many ice creams are shown?

A	B	C
zero	four	six
D		
two		

4

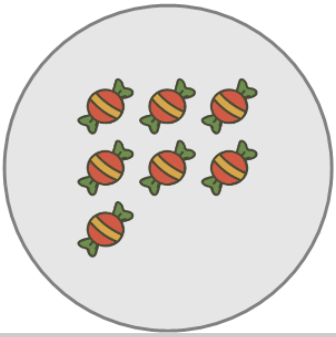

How many candies are shown?

A	B
eleven	two
C	D
nine	seven
E	
three	

5

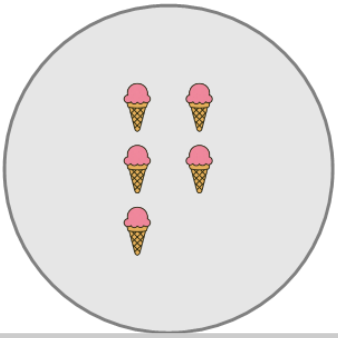

How many ice creams are shown?

A	B	C
one	nine	five
D	E	
zero	seven	

6

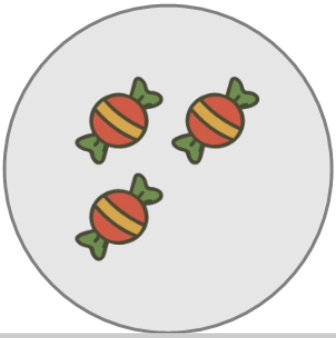

How many candies are shown?

A	B	C
three	six	five
D	E	
seven	one	

7

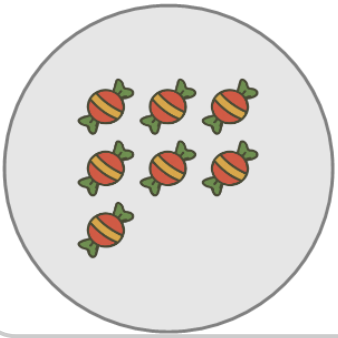

How many candies are shown?

A	B	C
three	seven	two
D		
five		

8

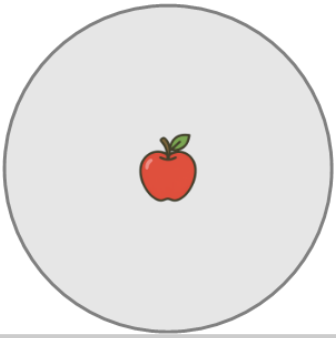

How many apples are shown?

A	B	C
one	five	four
D		
three		