Name _____

Classifying Polygons by Sides - Reversed

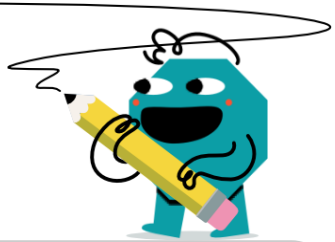

1

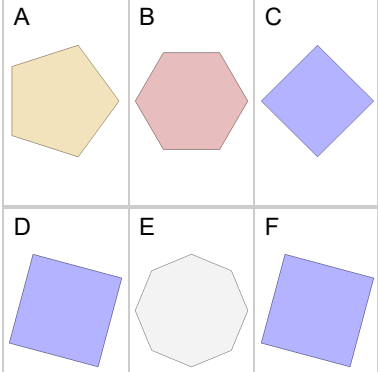

Select the shape that is named

Hexagon

2

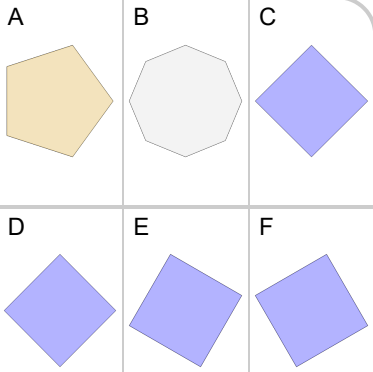

Select the shape that is named

Octagon

3

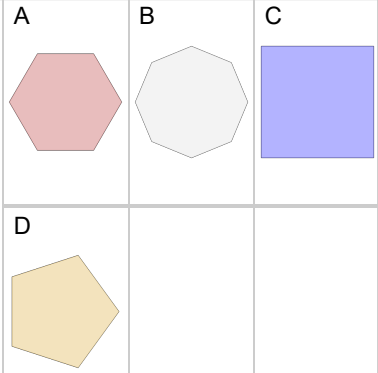

Select the shape that is named

Square

4

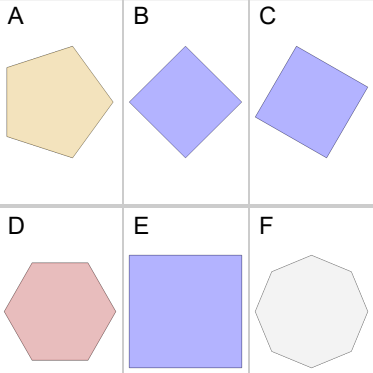

Select the shape that is named

Pentagon