Name

Time - Telling - Minute to Minute Hand (Five Minutes) - 12 O'Clock

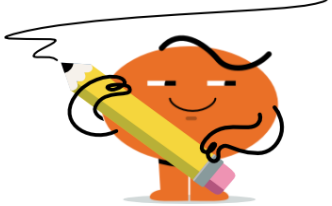

1 Which clock shows this number of minutes?

50 minutes

A 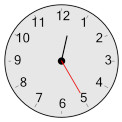
B 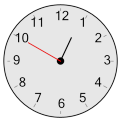
C 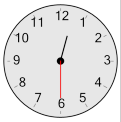
D 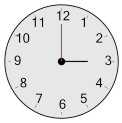
E 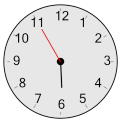
F 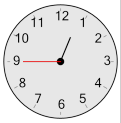

2 Which clock shows this number of minutes?

15 minutes

A 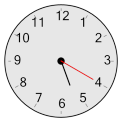
B 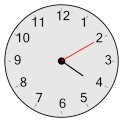
C 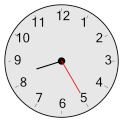
D 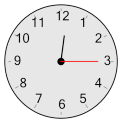
E 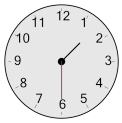
F 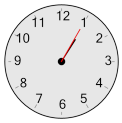

3 Which clock shows this number of minutes?

40 minutes

A 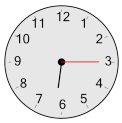
B 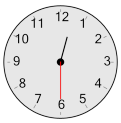
C 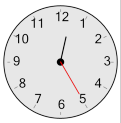
D 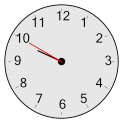
E 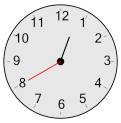
F 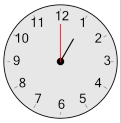

4 Which clock shows this number of minutes?

25 minutes

A 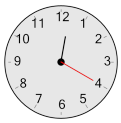
B 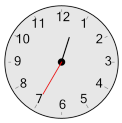
C 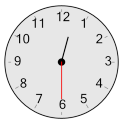
D 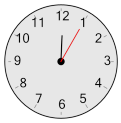
E 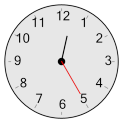
F 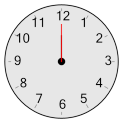

5 Which clock shows this number of minutes?

30 minutes

A 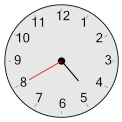
B 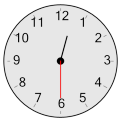
C 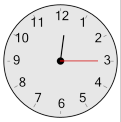
D 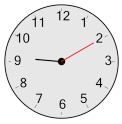
E 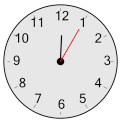
F 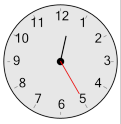

6 Which clock shows this number of minutes?

45 minutes

A 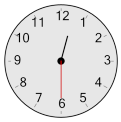
B 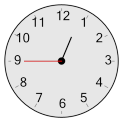
C 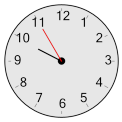
D 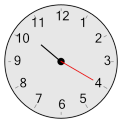
E 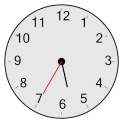
F 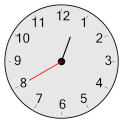

7 Which clock shows this number of minutes?

55 minutes

A 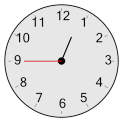
B 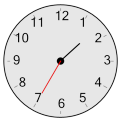
C 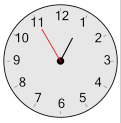
D 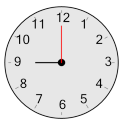
E 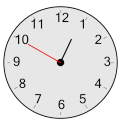
F 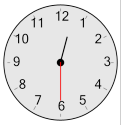

8 Which clock shows this number of minutes?

20 minutes

A 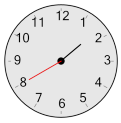
B 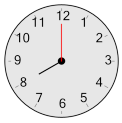
C 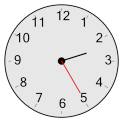
D 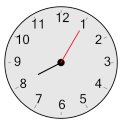
E 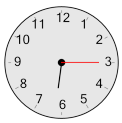
F 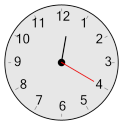

© Mobius Math Academy