Name

# Time - Telling - Minute to Minute Hand (Quarter Hours)

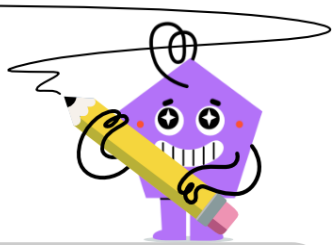

**1** Which clock shows this number of minutes? 45 minutes

A

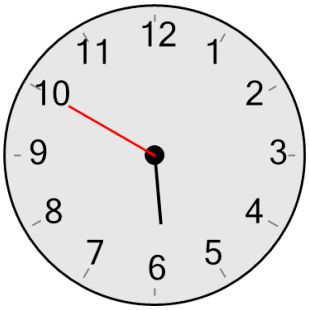

B

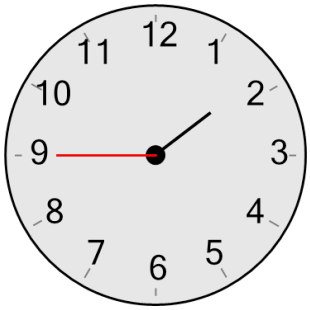

**2** Which clock shows this number of minutes? 30 minutes

A

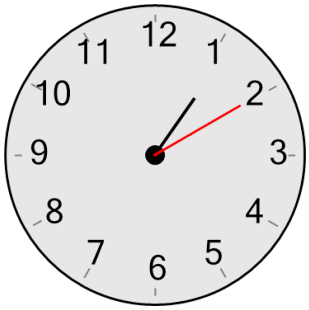

B

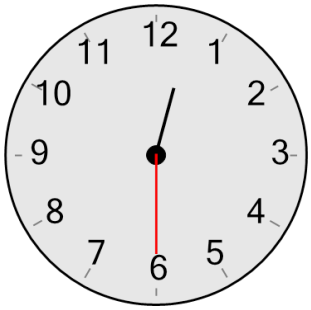

**3** Which clock shows this number of minutes? 15 minutes

A

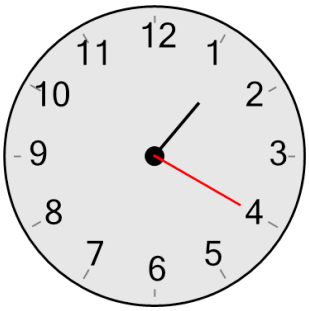

B

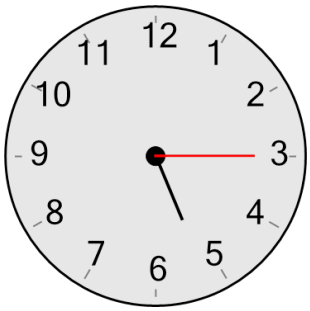

**4** Which clock shows this number of minutes? 0 minutes

A

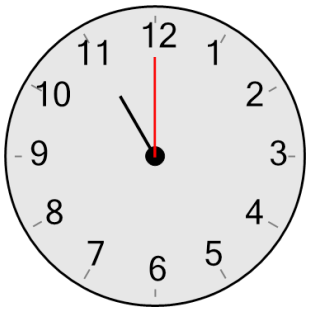

B

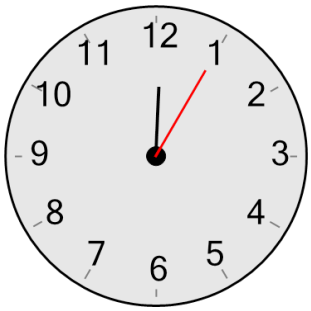