Name

# Time - Telling - Clock to Digital - Five Minutes

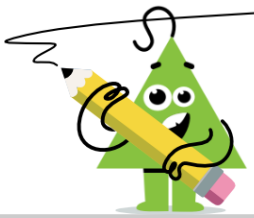

**1**

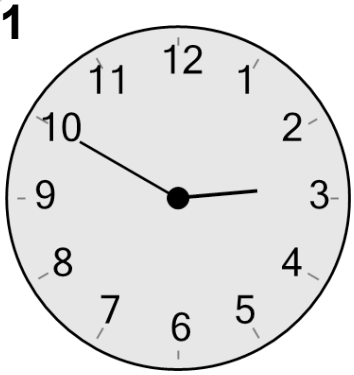

What time is shown on this clock?

| A | B |
|---|---|
| 2:50 | 4:40 |

**2**

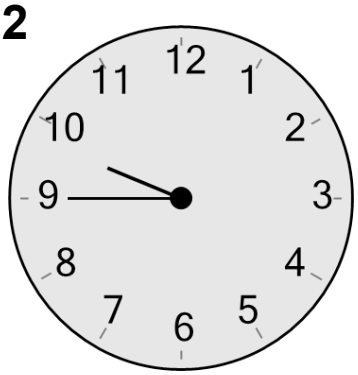

What time is shown on this clock?

| A | B |
|---|---|
| 5:59 | 9:45 |

**3**

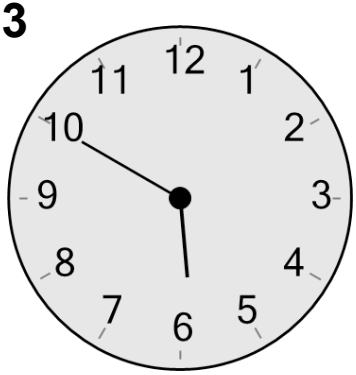

What time is shown on this clock?

| A | B |
|---|---|
| 5:50 | 4:59 |

**4**

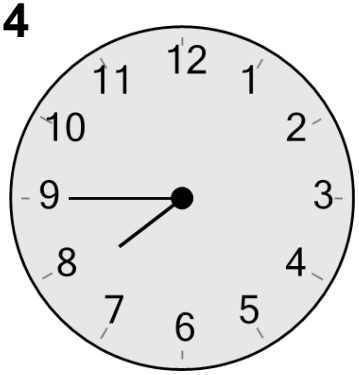

What time is shown on this clock?

| A | B |
|---|---|
| 7:45 | 3:55 |

**5**

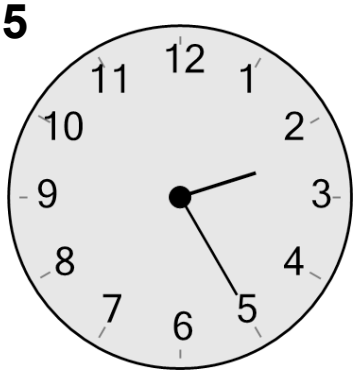

What time is shown on this clock?

| A | B |
|---|---|
| 2:25 | 4:30 |

**6**

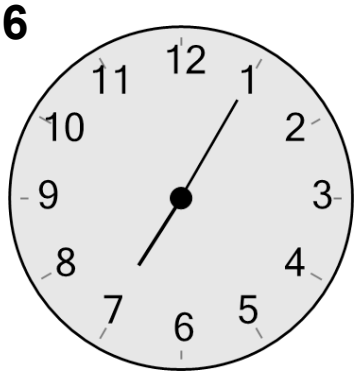

What time is shown on this clock?

| A | B |
|---|---|
| 11:15 | 7:05 |

**7**

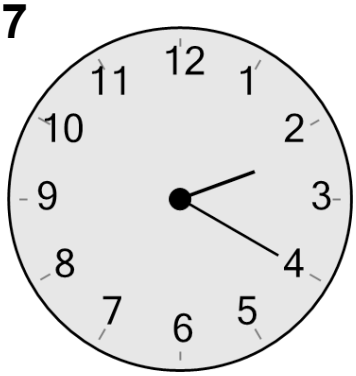

What time is shown on this clock?

| A | B |
|---|---|
| 1:15 | 2:20 |

**8**

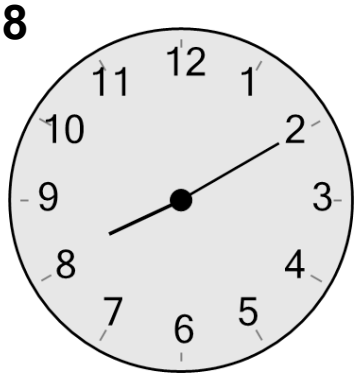

What time is shown on this clock?

| A | B |
|---|---|
| 8:10 | 4:00 |