Name

Time - Telling - Digital to Clock - Half Hours

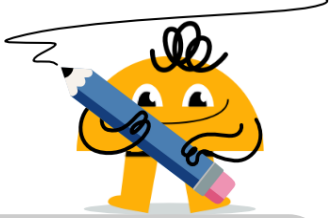

1

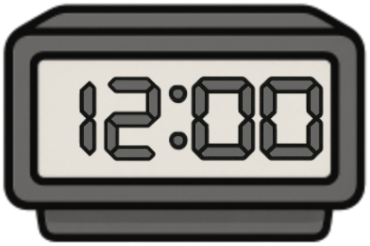

Which clock shows the time indicated

A 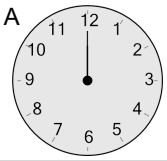

B 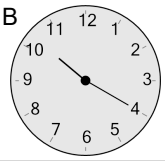

2

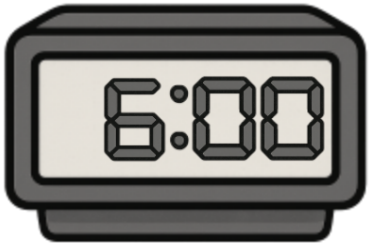

Which clock shows the time indicated

A 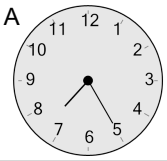

B 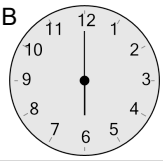

3

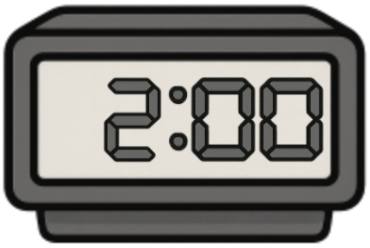

Which clock shows the time indicated

A 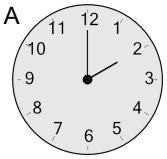

B 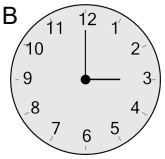

4

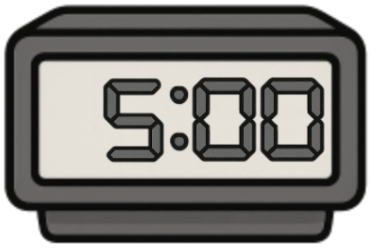

Which clock shows the time indicated

A 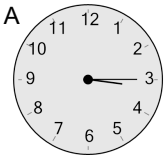

B 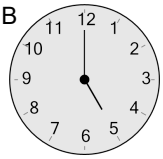

5

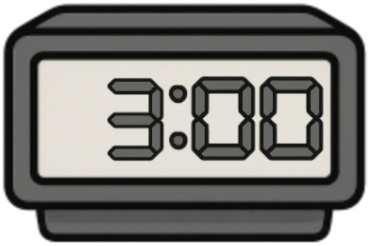

Which clock shows the time indicated

A 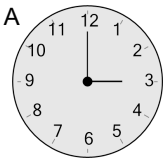

B 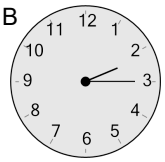

6

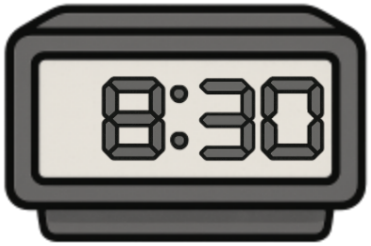

Which clock shows the time indicated

A 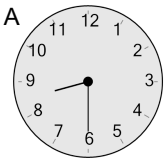

B 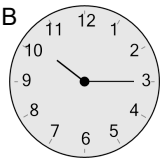

7

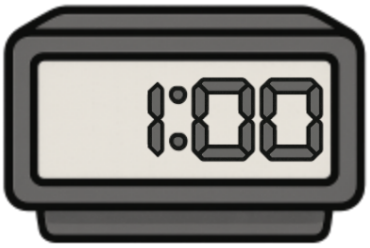

Which clock shows the time indicated

A 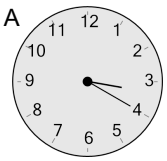

B 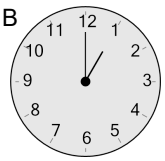

8

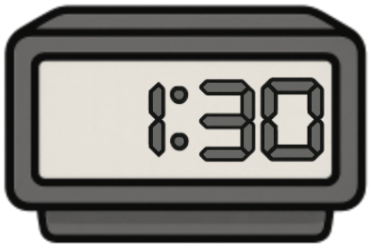

Which clock shows the time indicated

A 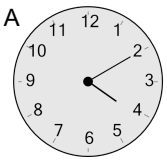

B 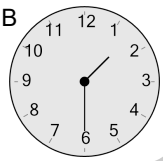