Name

Time - Telling - Words (Plain) to Clock - One Minutes

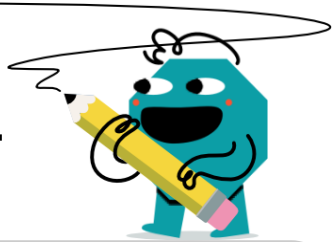

1 Which clock shows the time indicated — three fifty-eight

A

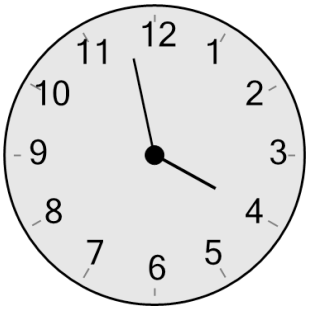

B

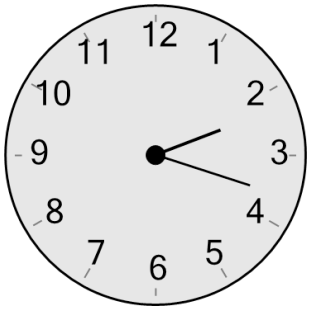

2 Which clock shows the time indicated — twelve nineteen

A

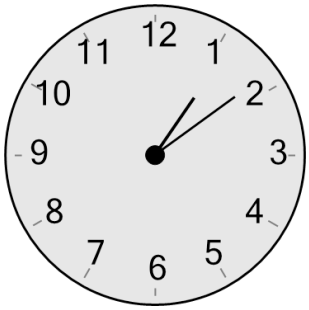

B

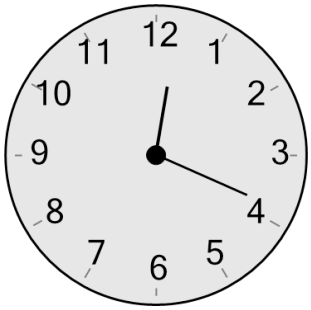

3 Which clock shows the time indicated — six oh seven

A

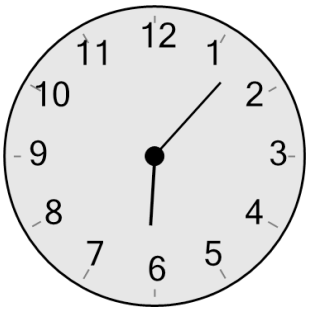

B

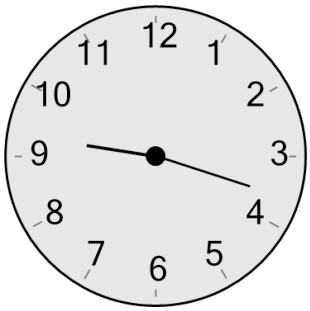

4 Which clock shows the time indicated — seven eighteen

A

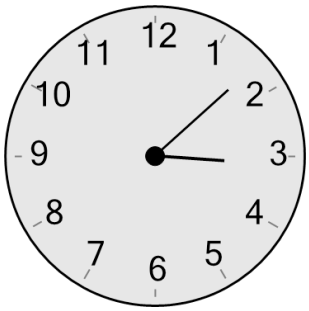

B

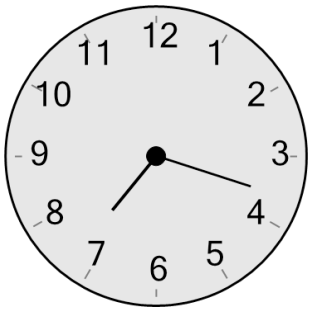

5 Which clock shows the time indicated — two forty-four

A

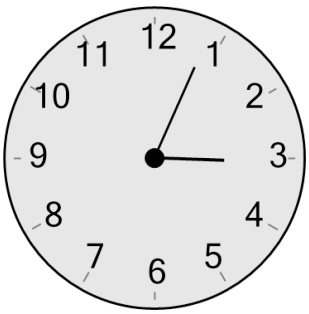

B

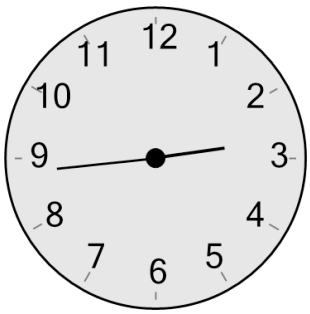

6 Which clock shows the time indicated — five twenty-five

A

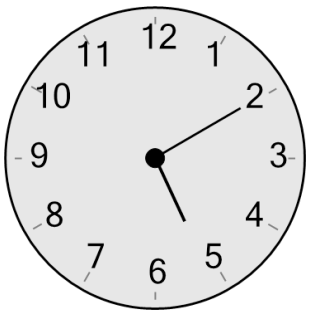

B

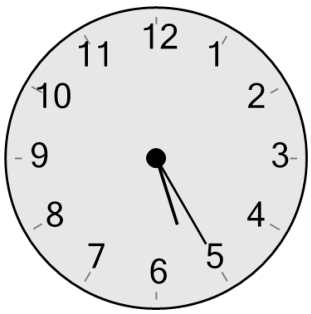

7 Which clock shows the time indicated — nine oh five

A

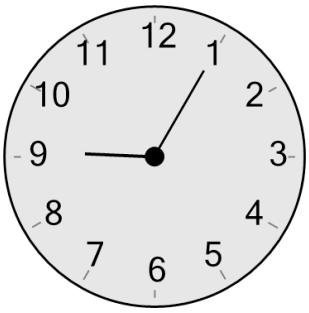

B

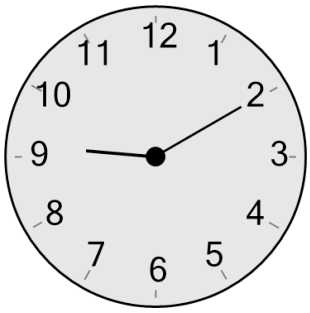

8 Which clock shows the time indicated — ten twenty-seven

A

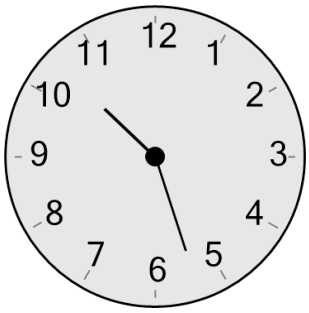

B

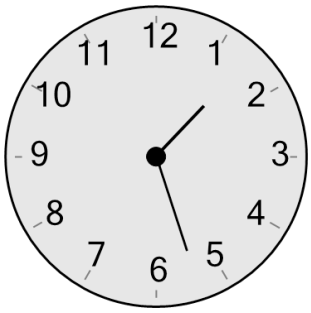