Name

Time - Telling - Words (Plain) to Clock - Quarter Hours

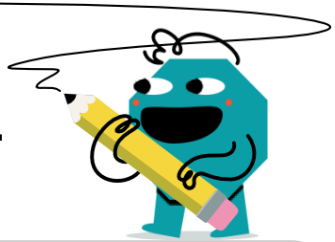

1 Which clock shows the time indicated — nine fifteen

A

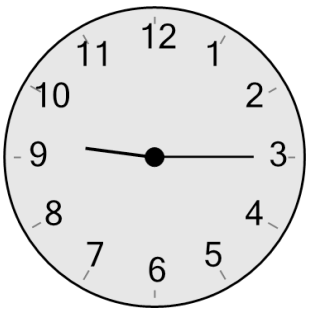

B

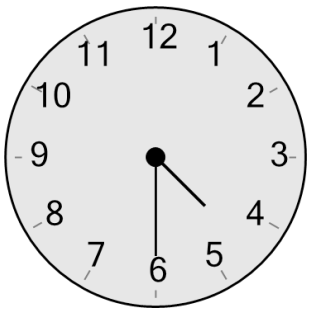

2 Which clock shows the time indicated — seven thirty

A

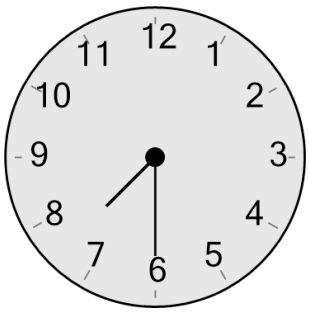

B

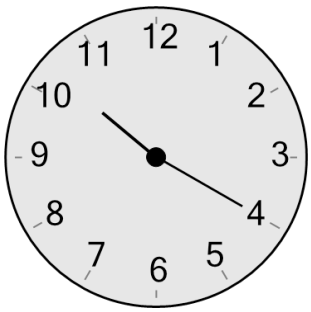

3 Which clock shows the time indicated — six o'clock

A

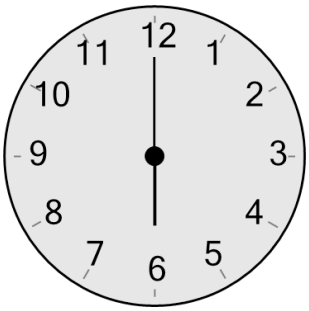

B

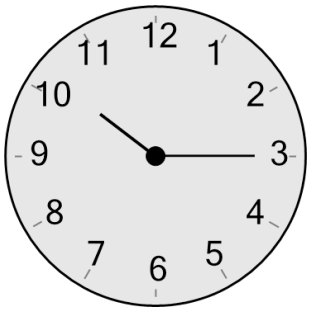

4 Which clock shows the time indicated — five thirty

A

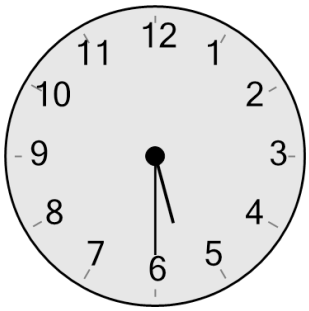

B

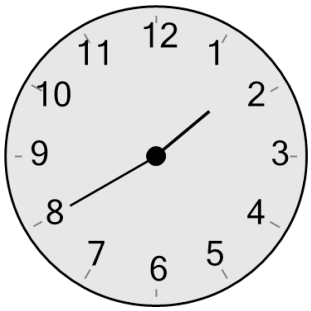

5 Which clock shows the time indicated — twelve fifteen

A

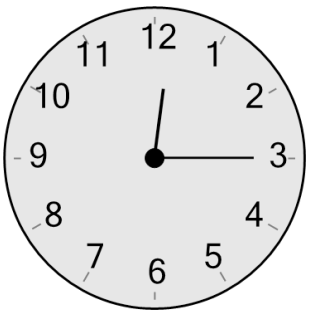

B

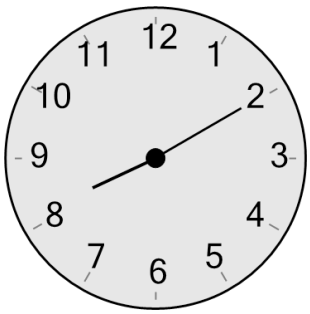

6 Which clock shows the time indicated — two thirty

A

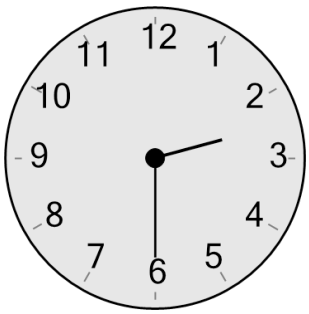

B

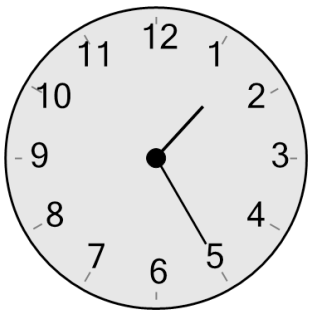

7 Which clock shows the time indicated — twelve forty-five

A

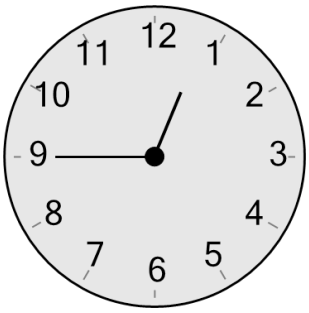

B

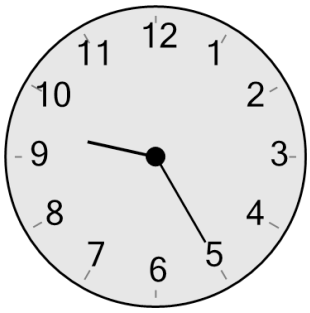

8 Which clock shows the time indicated — seven fifteen

A

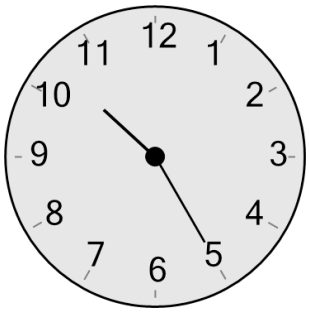

B

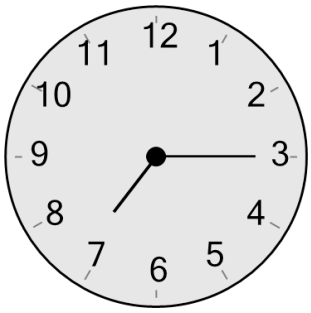