Name

Time - Telling - Words to Clock - Five Minutes

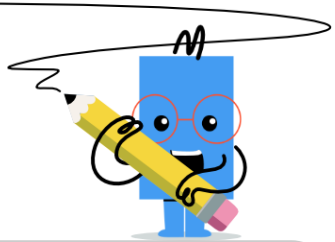

1 Which clock shows the time indicated — five to three

A

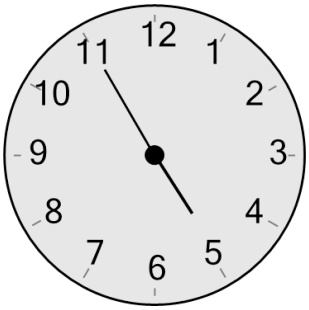

B

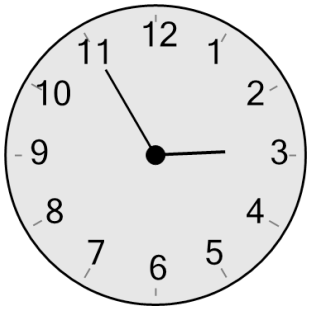

2 Which clock shows the time indicated — twenty to one

A

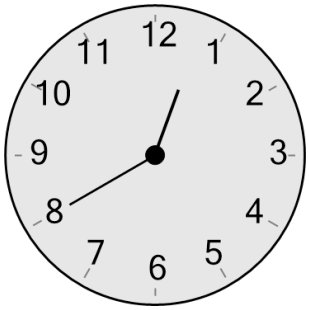

B

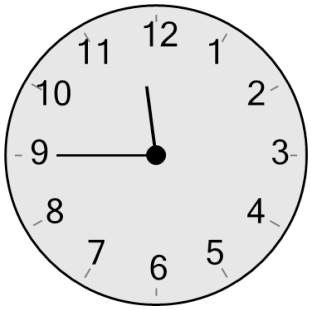

3 Which clock shows the time indicated — quarter past ten

A

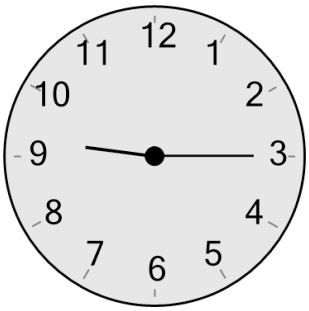

B

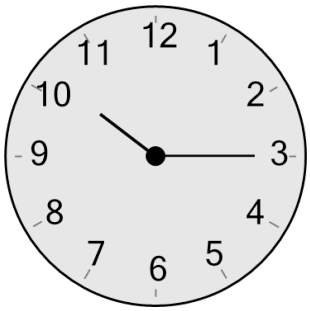

4 Which clock shows the time indicated — ten to one

A

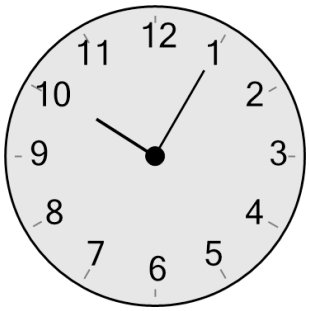

B

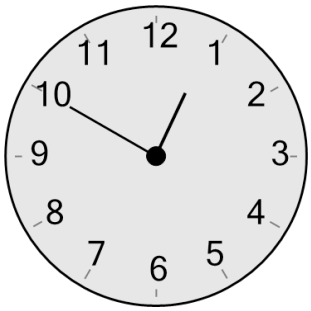

5 Which clock shows the time indicated — twenty to twelve

A

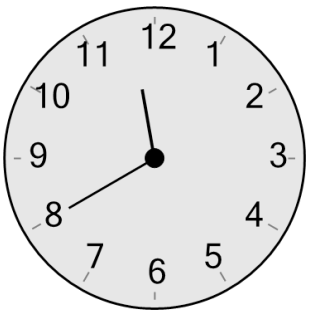

B

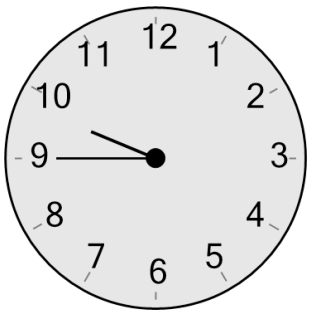

6 Which clock shows the time indicated — two ten

A

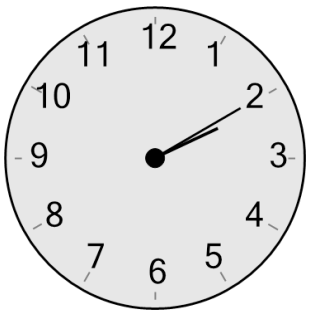

B

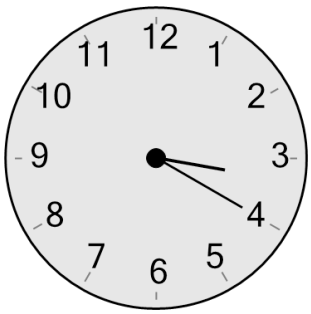

7 Which clock shows the time indicated — quarter to six

A

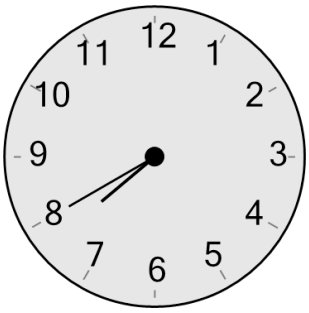

B

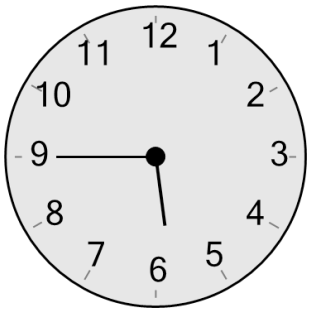

8 Which clock shows the time indicated — eight oh five

A

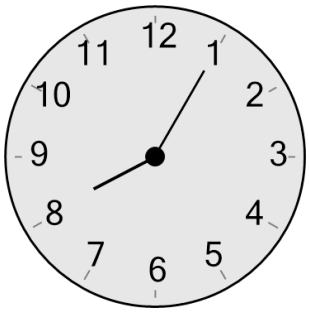

B

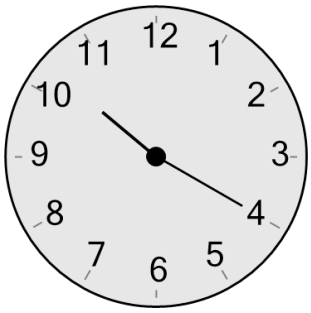