Name

Time - Telling - Words to Clock - Quarter Hours

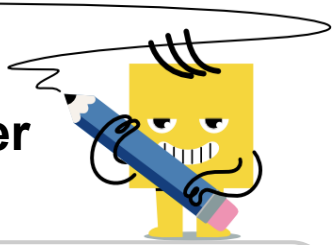

1 Which clock shows the time indicated — quarter past four

A

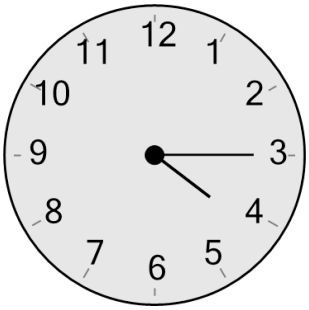

B

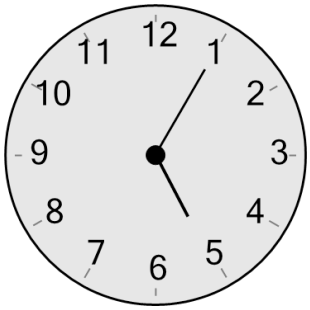

2 Which clock shows the time indicated — half past ten

A

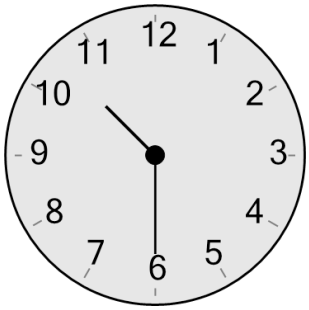

B

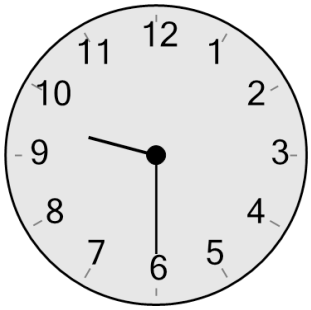

3 Which clock shows the time indicated — half past eight

A

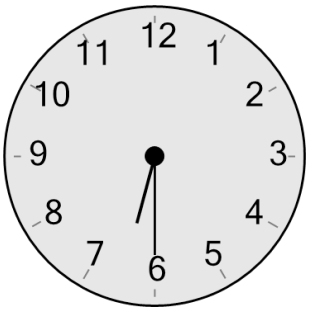

B

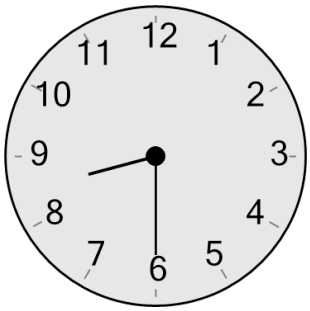

4 Which clock shows the time indicated — quarter to eleven

A

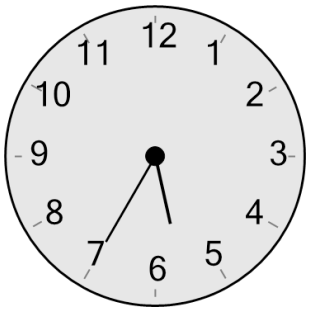

B

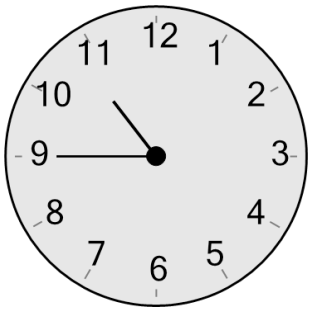

5 Which clock shows the time indicated — half past six

A

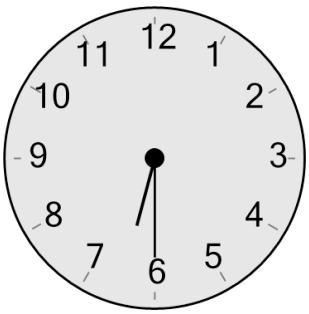

B

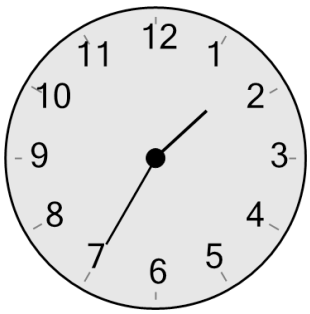

6 Which clock shows the time indicated — half past three

A

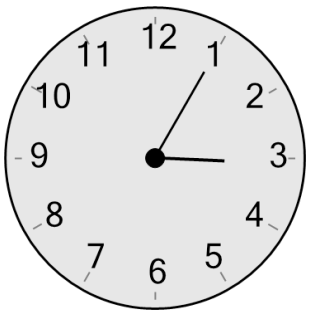

B

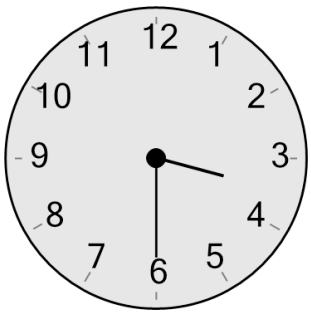

7 Which clock shows the time indicated — quarter past seven

A

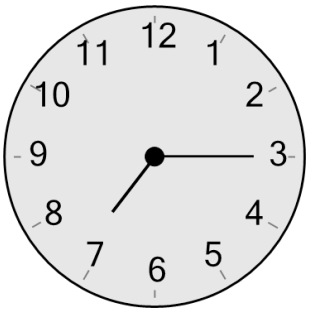

B

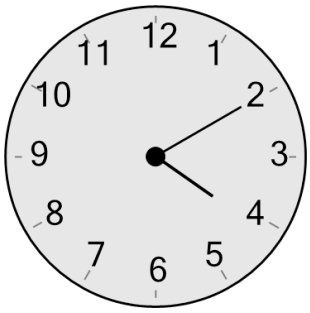

8 Which clock shows the time indicated — three o'clock

A

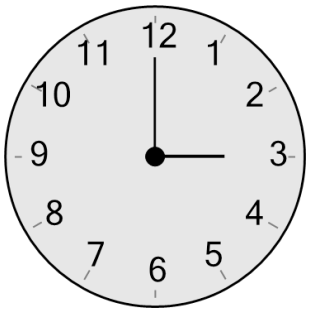

B

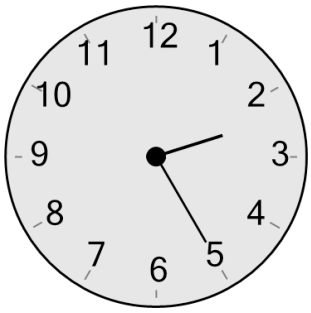